Name (print): _____ Userid: _____

# Lab 5 AVL Tree worksheet

**Directions:** Insert the following elements into the trees shown. Draw the resulting tree.

**1)**

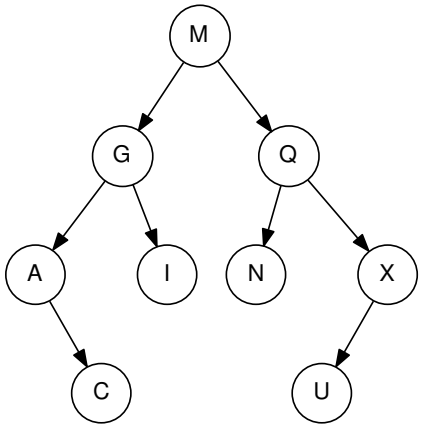

**Insert F**

**Tree after insertion:**

**2) Insert N**

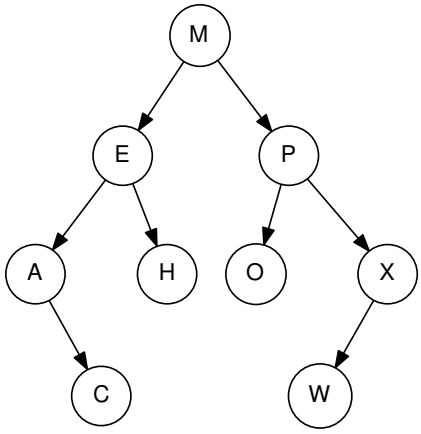


**Tree after insertion:**

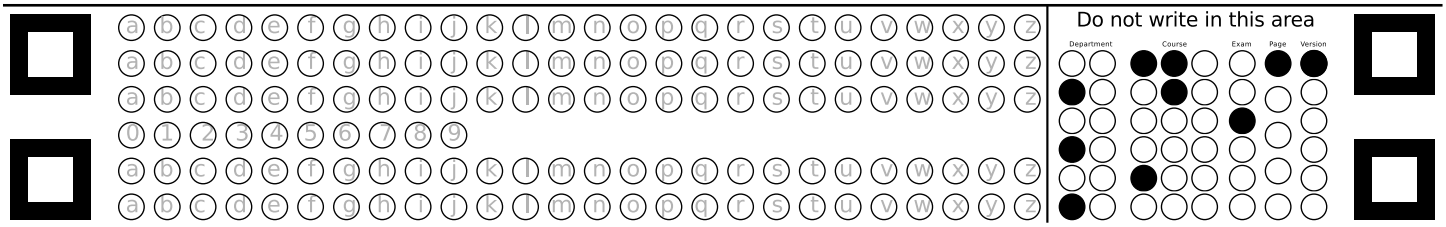

Name (print): _____ Userid: _____

# Lab 5 AVL Tree worksheet, page 2

**3)**

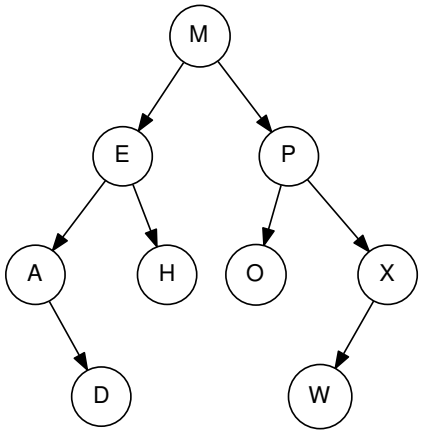

**Insert B**

**Tree after insertion:**

**4)**

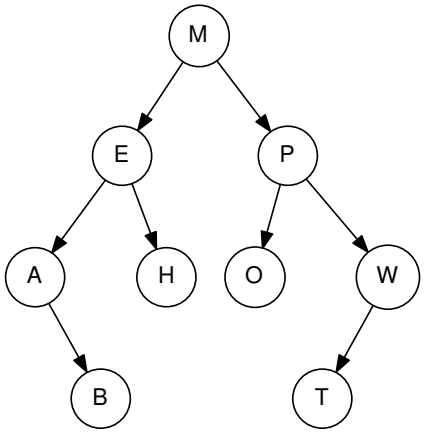

**Insert V**

**Tree after insertion:**